World Geography - Continents Name:

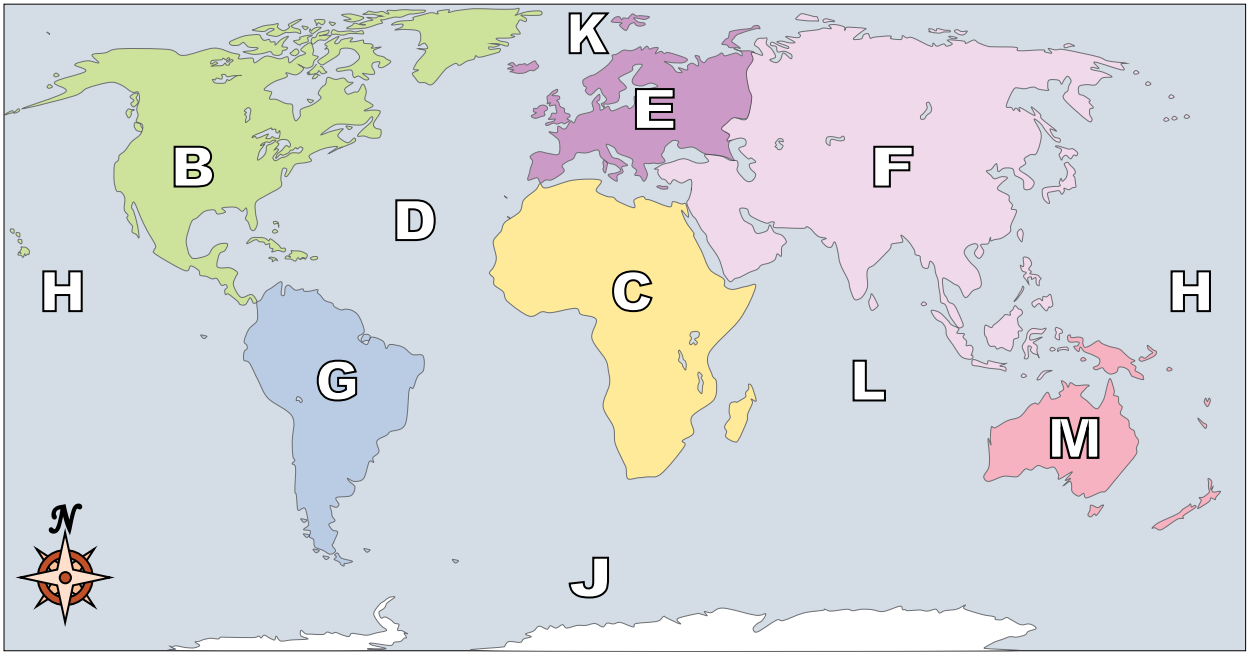

**Using the map below, determine which letter represents each continent or ocean.**

**1)** North America _____

**2)** Africa _____

**3)** Southern Ocean _____

**4)** Pacific Ocean _____

**5)** Atlantic Ocean _____

**6)** Indian Ocean _____

**7)** Australia _____

**8)** Asia _____

**9)** Arctic Ocean _____

**10)** Europe _____

**11)** South America _____

**12)** Antarctica _____

**13)** Which ocean touches Africa's eastern border?
A. Indian Ocean B. Pacific Ocean C. Atlantic Ocean D. Arctic Ocean

**14)** Which ocean touches South America's western border?
A. Atlantic Ocean B. Arctic Ocean C. Indian Ocean D. Pacific Ocean

**15)** If you were in Europe and went south which continent would you end up in?
A. South America B. North America C. Asia D. Africa

**16)** If you were in Europe and went east which continent would you end up in?
A. Asia B. Antarctica C. Australia D. South America

**17)** If you were in South America and flew east to Australia which continent would you fly over?
A. North America B. Antarctica C. Africa D. Europe

**Answers**

1. _____
2. _____
3. _____
4. _____
5. _____
6. _____
7. _____
8. _____
9. _____
10. _____
11. _____
12. _____
13. _____
14. _____
15. _____
16. _____
17. _____



| | | | | | | | | | | |
|---|---|---|---|---|---|---|---|---|---|---|
| 1-10 | 94 | 88 | 82 | 76 | 71 | 65 | 59 | 53 | 47 | 41 |
| 11-17 | 35 | 29 | 24 | 18 | 12 | 6 | 0 | | | |

World Geography - Continents

Name: **Answer Key**

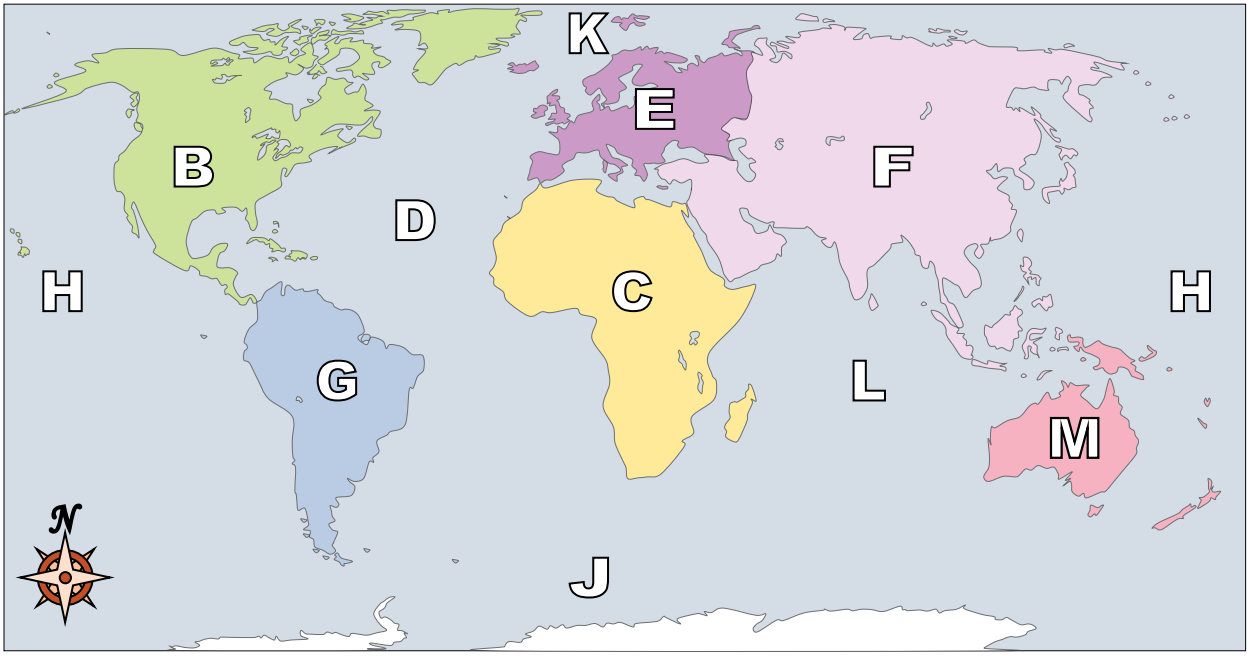

**Using the map below, determine which letter represents each continent or ocean.**

1) North America B

2) Africa C

3) Southern Ocean J

4) Pacific Ocean H

5) Atlantic Ocean D

6) Indian Ocean L

7) Australia M

8) Asia F

9) Arctic Ocean K

10) Europe E

11) South America G

12) Antarctica A

13) Which ocean touches Africa's eastern border?
A. Indian Ocean B. Pacific Ocean C. Atlantic Ocean D. Arctic Ocean

14) Which ocean touches South America's western border?
A. Atlantic Ocean B. Arctic Ocean C. Indian Ocean D. Pacific Ocean

15) If you were in Europe and went south which continent would you end up in?
A. South America B. North America C. Asia D. Africa

16) If you were in Europe and went east which continent would you end up in?
A. Asia B. Antarctica C. Australia D. South America

17) If you were in South America and flew east to Australia which continent would you fly over?
A. North America B. Antarctica C. Africa D. Europe

**Answers**

1. B
2. C
3. J
4. H
5. D
6. L
7. M
8. F
9. K
10. E
11. G
12. A
13. A
14. D
15. D
16. A
17. C



| | | | | | | | | | | |
|---|---|---|---|---|---|---|---|---|---|---|
| 1-10 | 94 | 88 | 82 | 76 | 71 | 65 | 59 | 53 | 47 | 41 |
| 11-17 | 35 | 29 | 24 | 18 | 12 | 6 | 0 | | | |